Matematyka - Poniedziałek

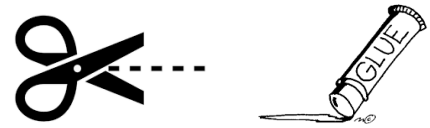


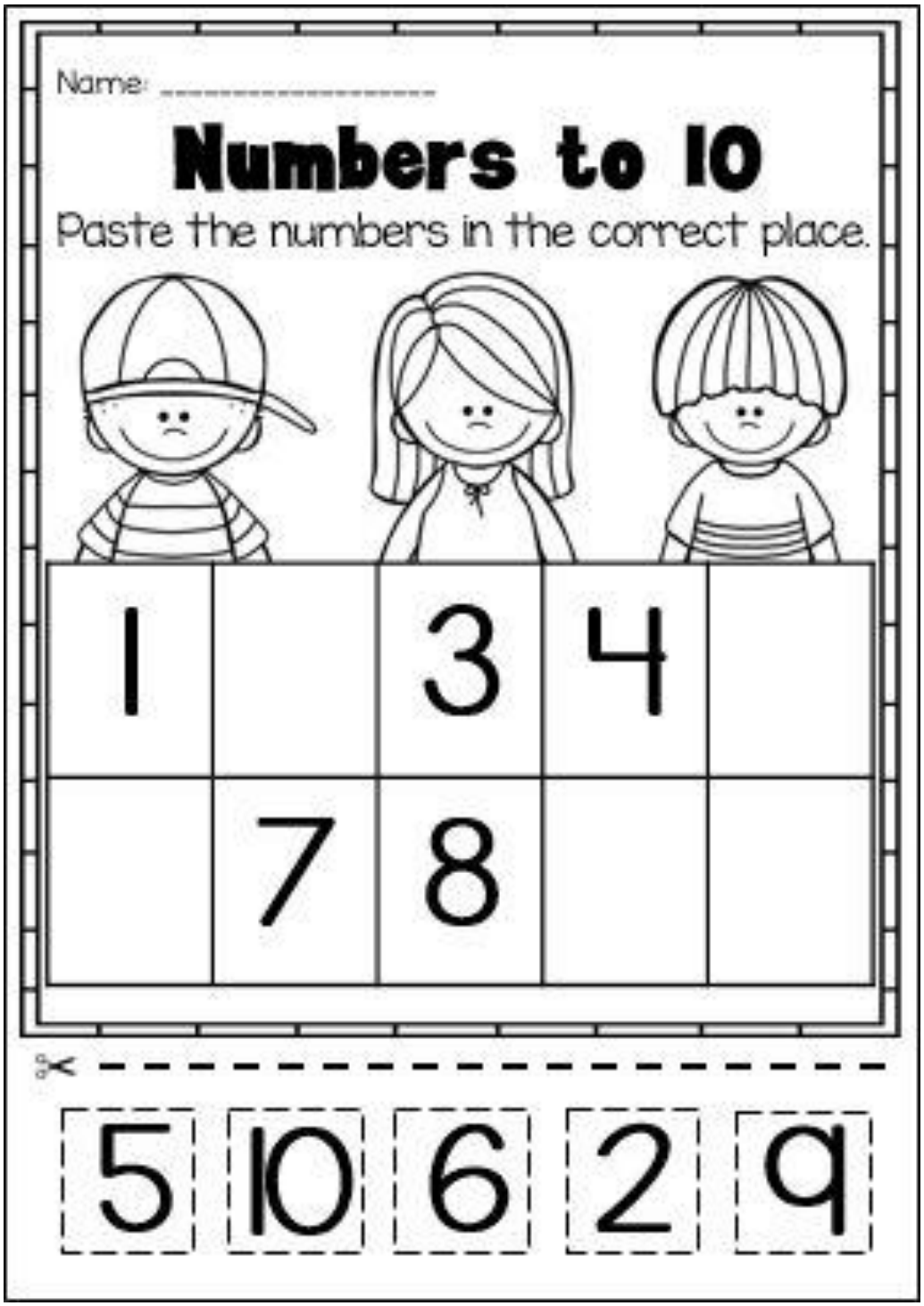

www.kaligrafowanie.pl

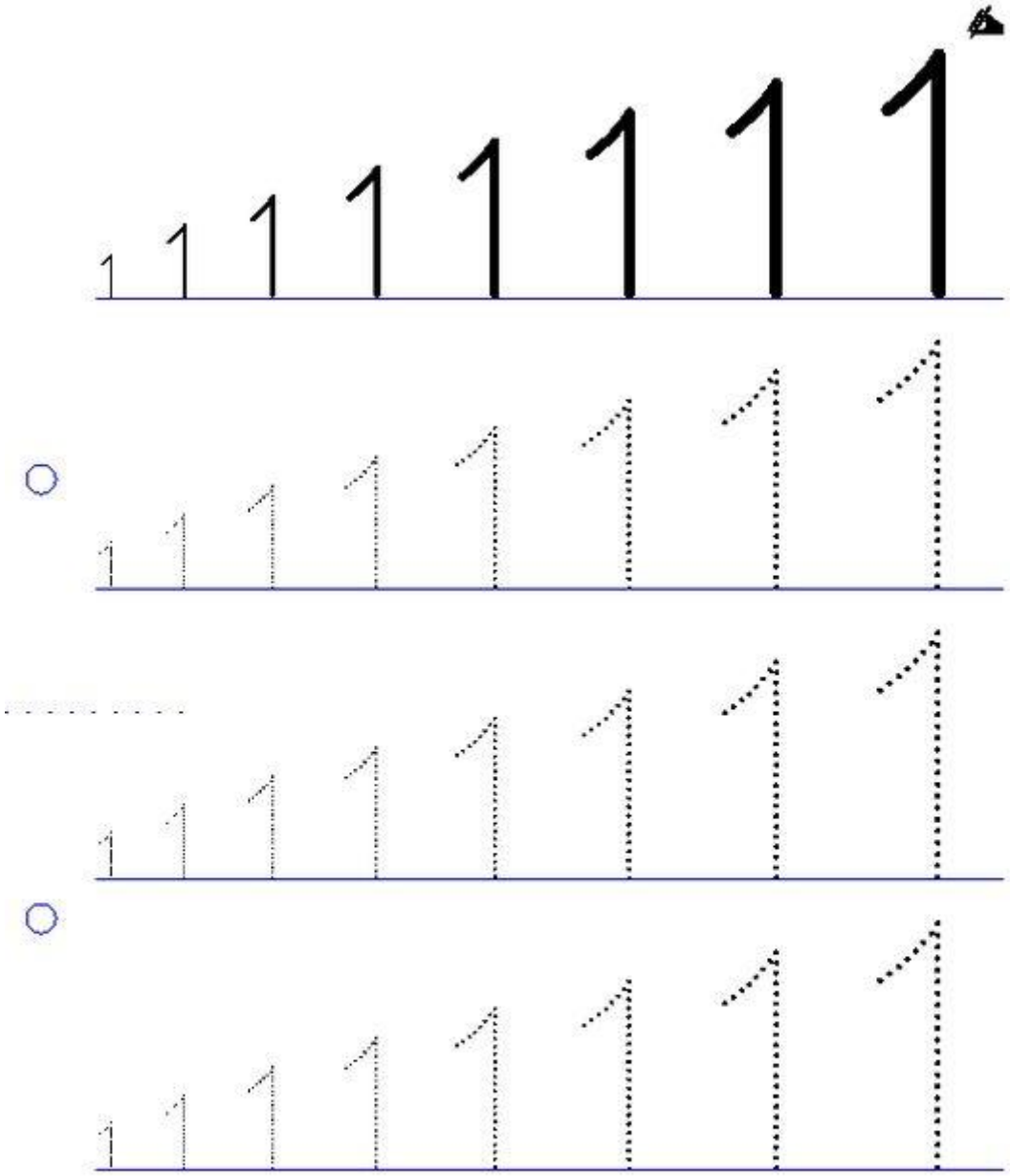

Kaligrafia, nauka pisania dla dzieci (Prawa autorskie zastrzeżone)

(C) RWR www.literomania.pl 2010

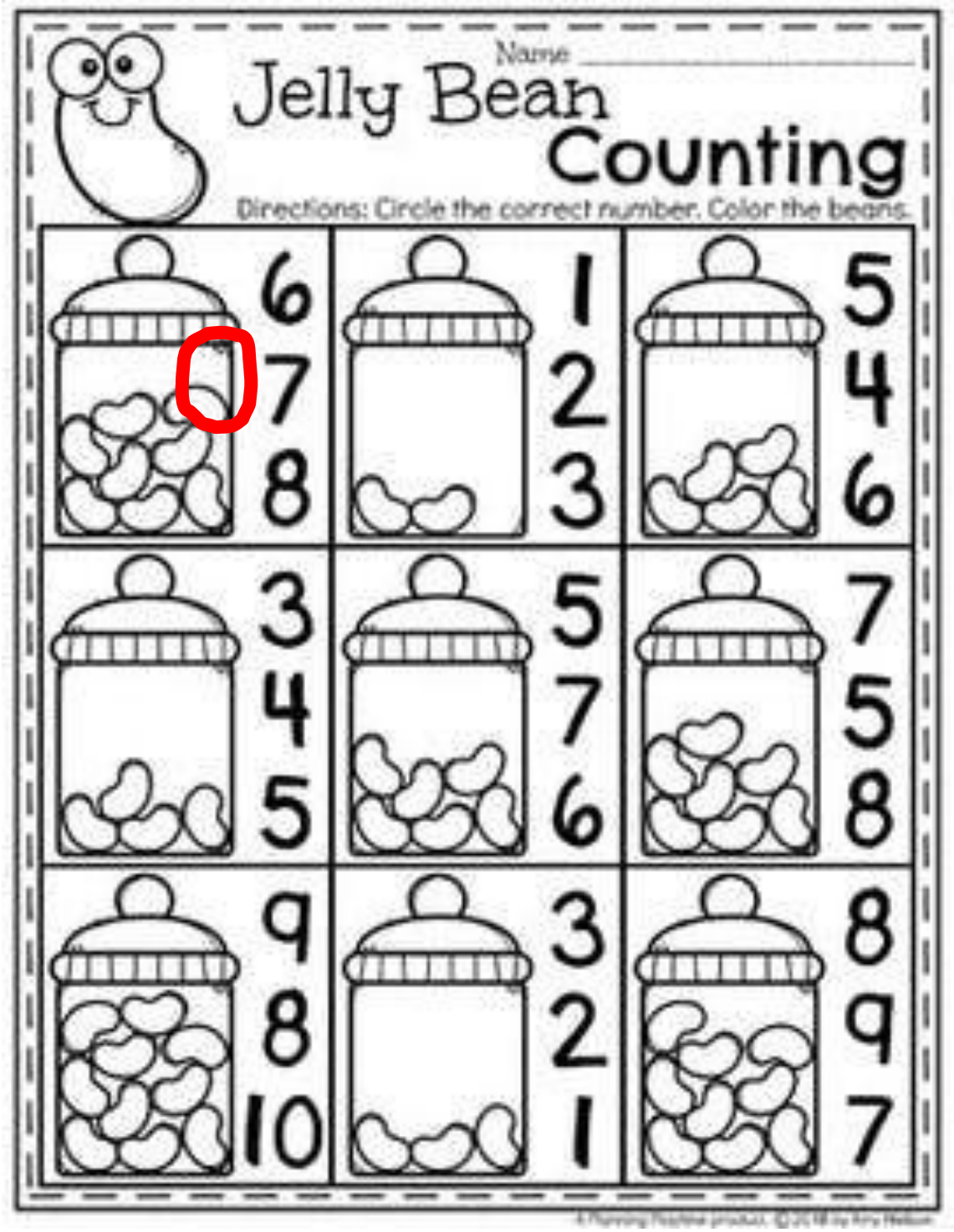
Name
Jelly Bean
Counting

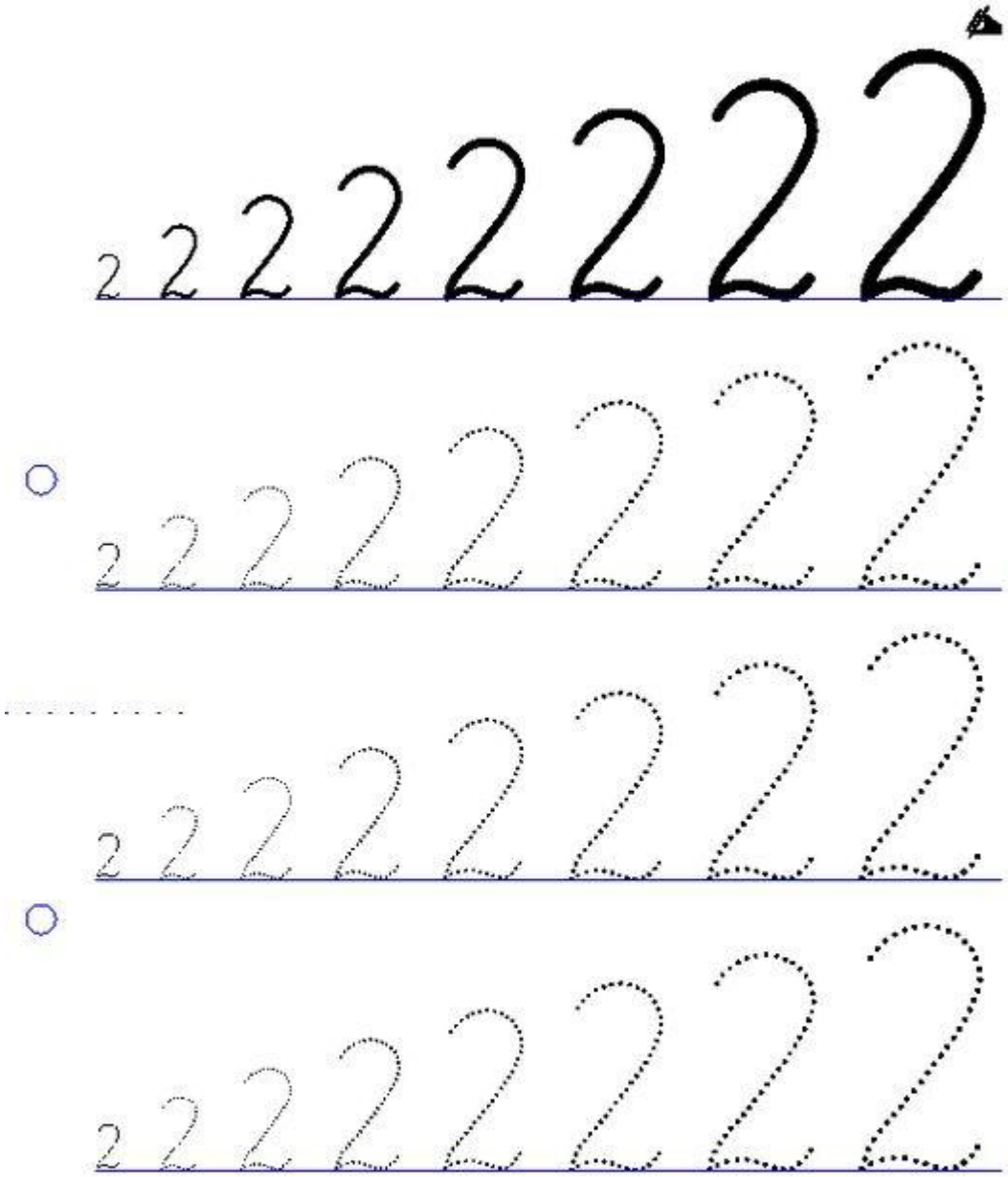

Directions: Circle the correct number. Color the beans.
6 7 8
1 2 3
5 4 6
3 4 5
5 7 6
7 5 8
9 8 10
3 2 1
8 9 7

Kaligrafia, nauka pisania dla dzieci (Prawa autorskie zastrzeżone)

(C) RWR www.literomania.pl 2010

# Count the Birds

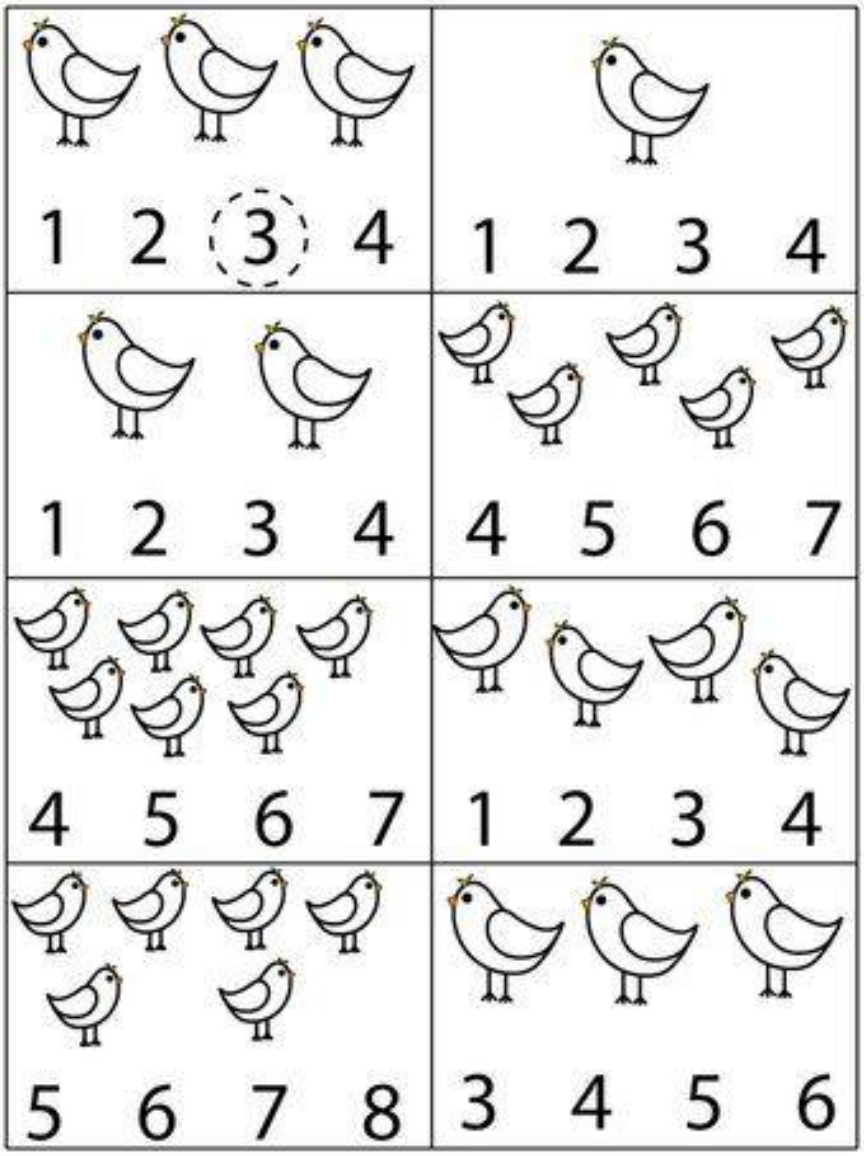


twistynoodle.com

3 3 3 3 3 3 3 3

3 3 3 3 3 3 3 3

3 3 3 3 3 3 3 3

3 3 3 3 3 3 3 3

Kaligrafia, nauka pisania dla dzieci (Prawa autorskie zastrzeżone)

(C) RWR www.literomania.pl 2010

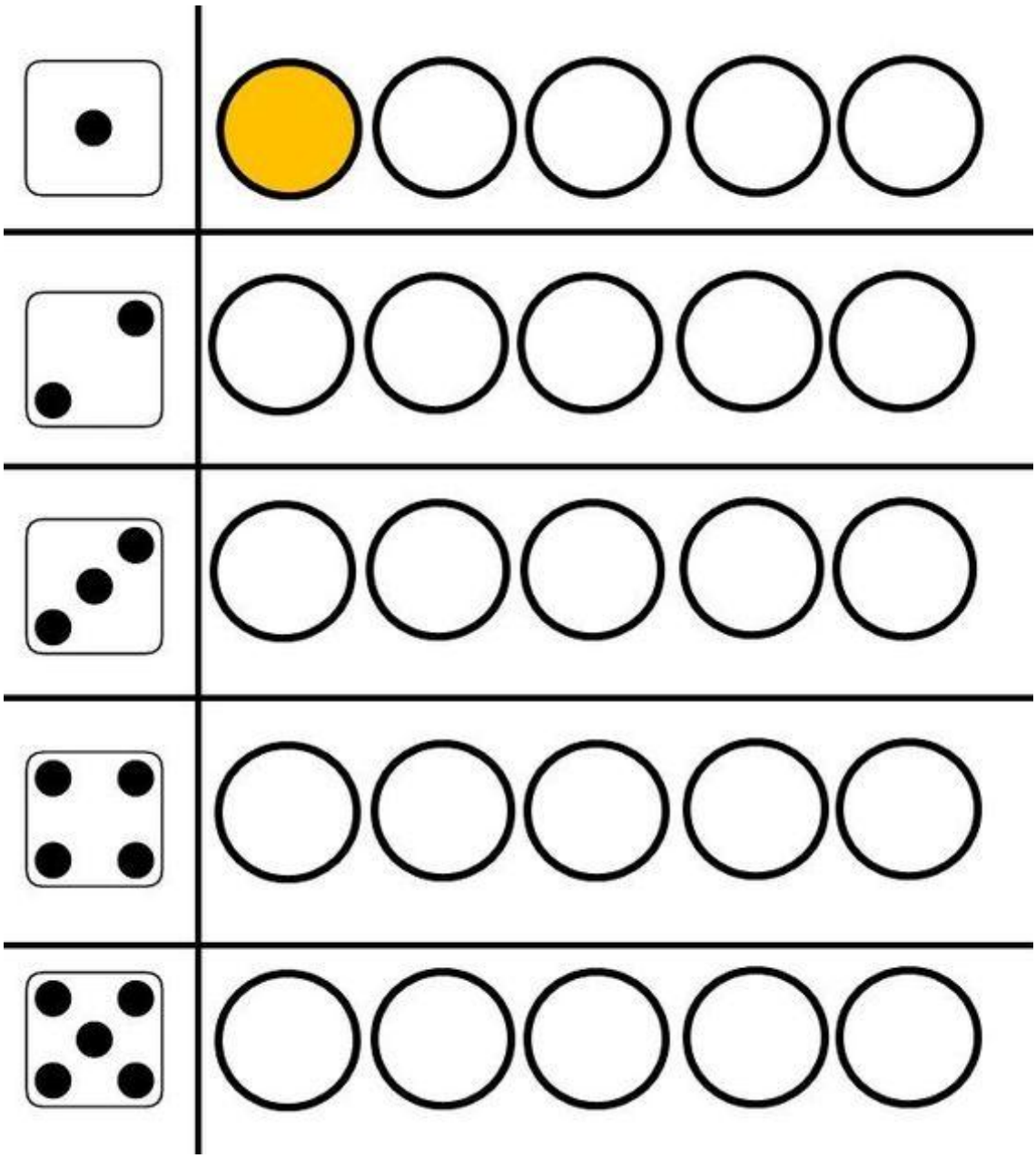

Matematyka – Czwartek

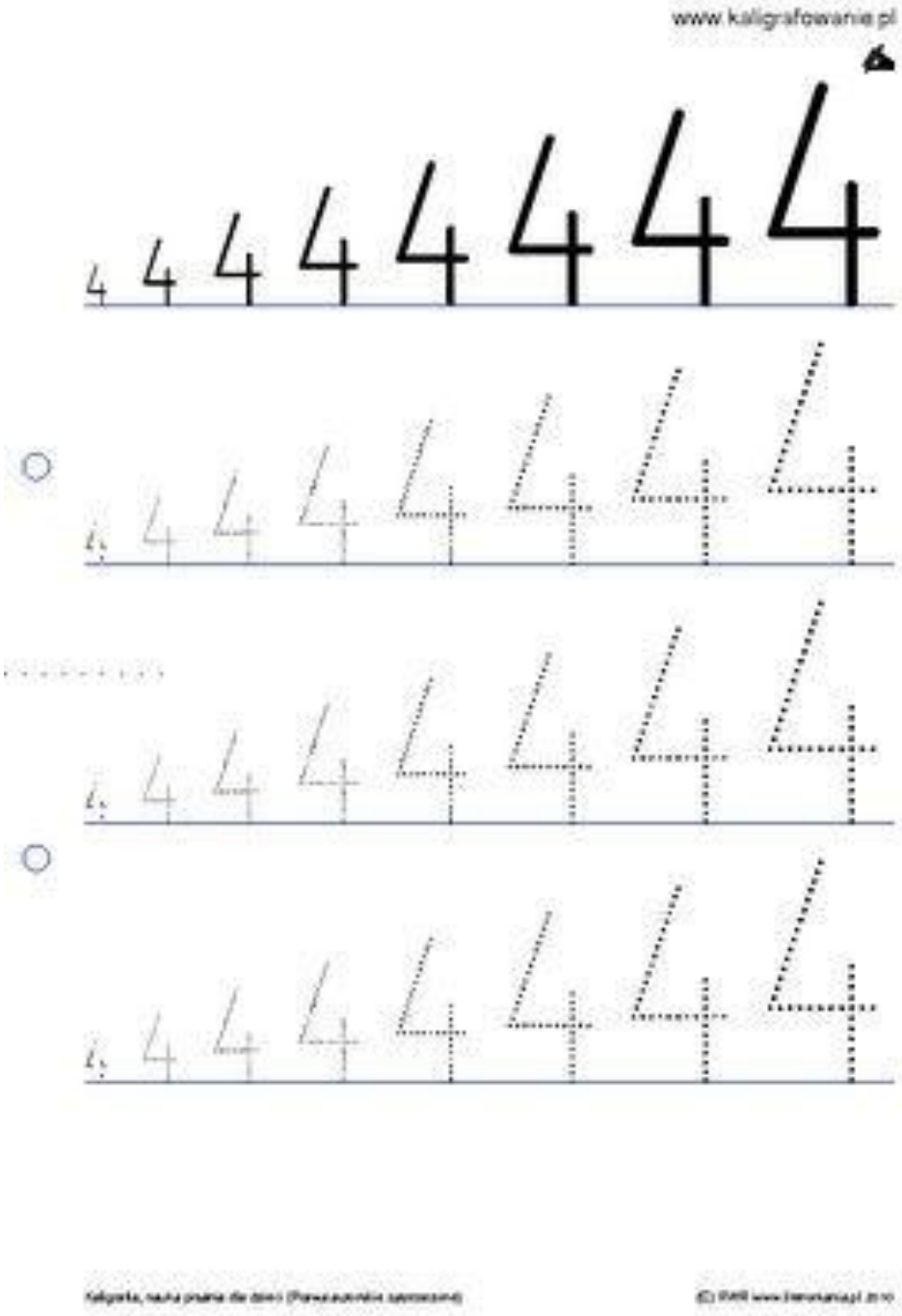
www.kaligrafowanie.pl

ESCOLA:_____

TURMA:_____ DATA:_____ /_____ /_____

ALUNO:_____

1 -

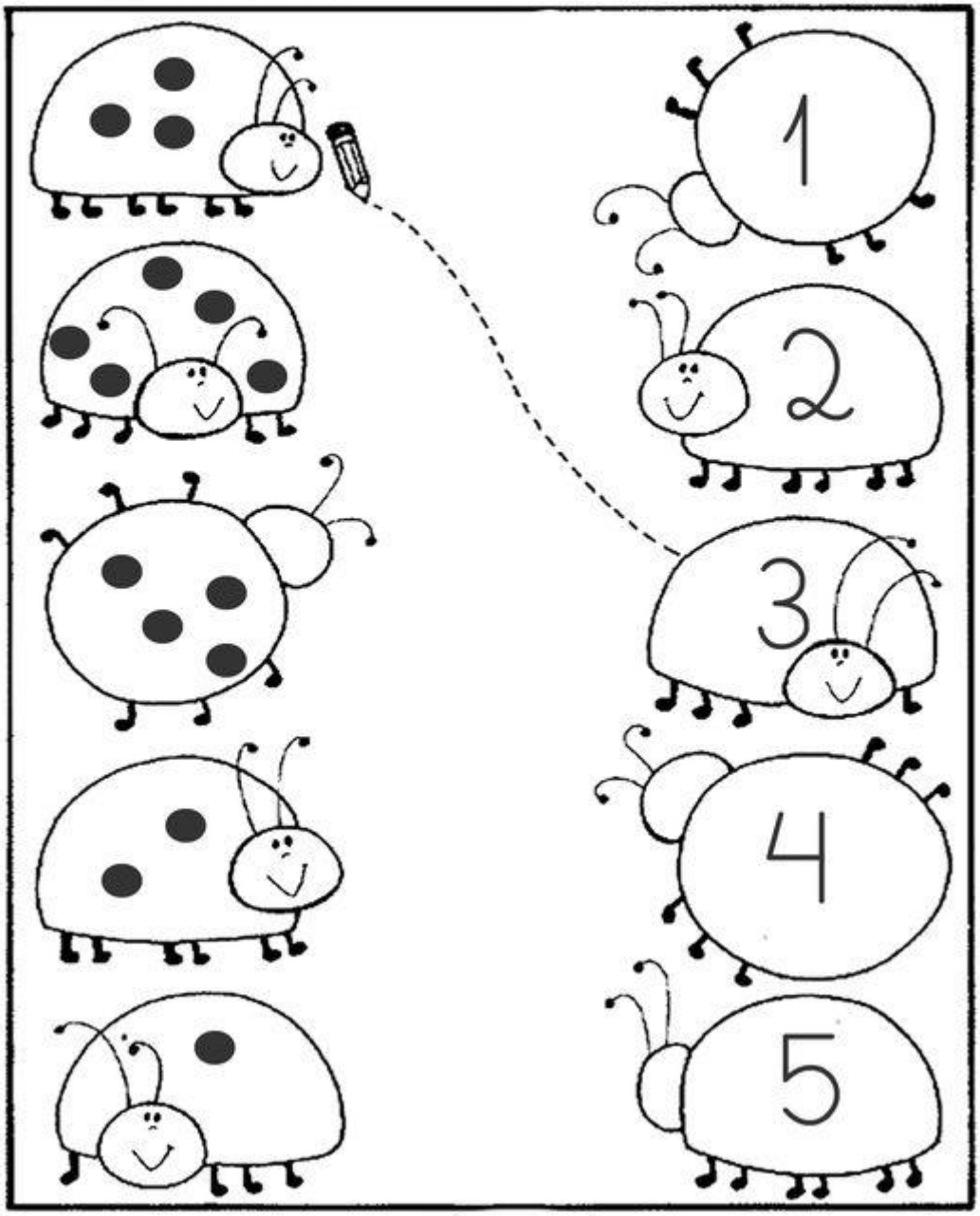

CONTE AS PINTINHAS DAS JOANINHAS E LIGUE-AS AO NUMERAL CORRESPONDENTE.

www.aartegeensinareaprender.com

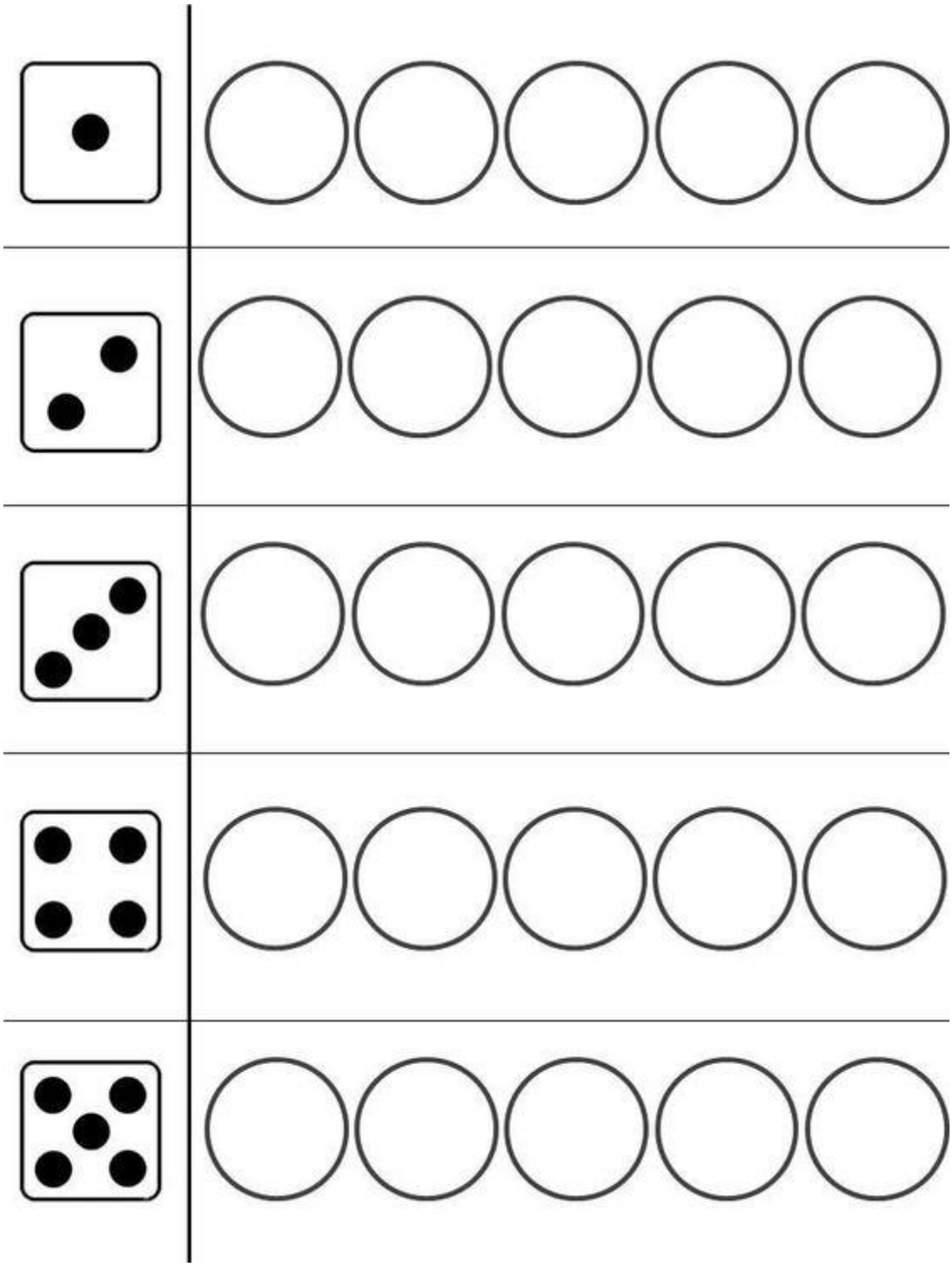

Matematyka – Piątek

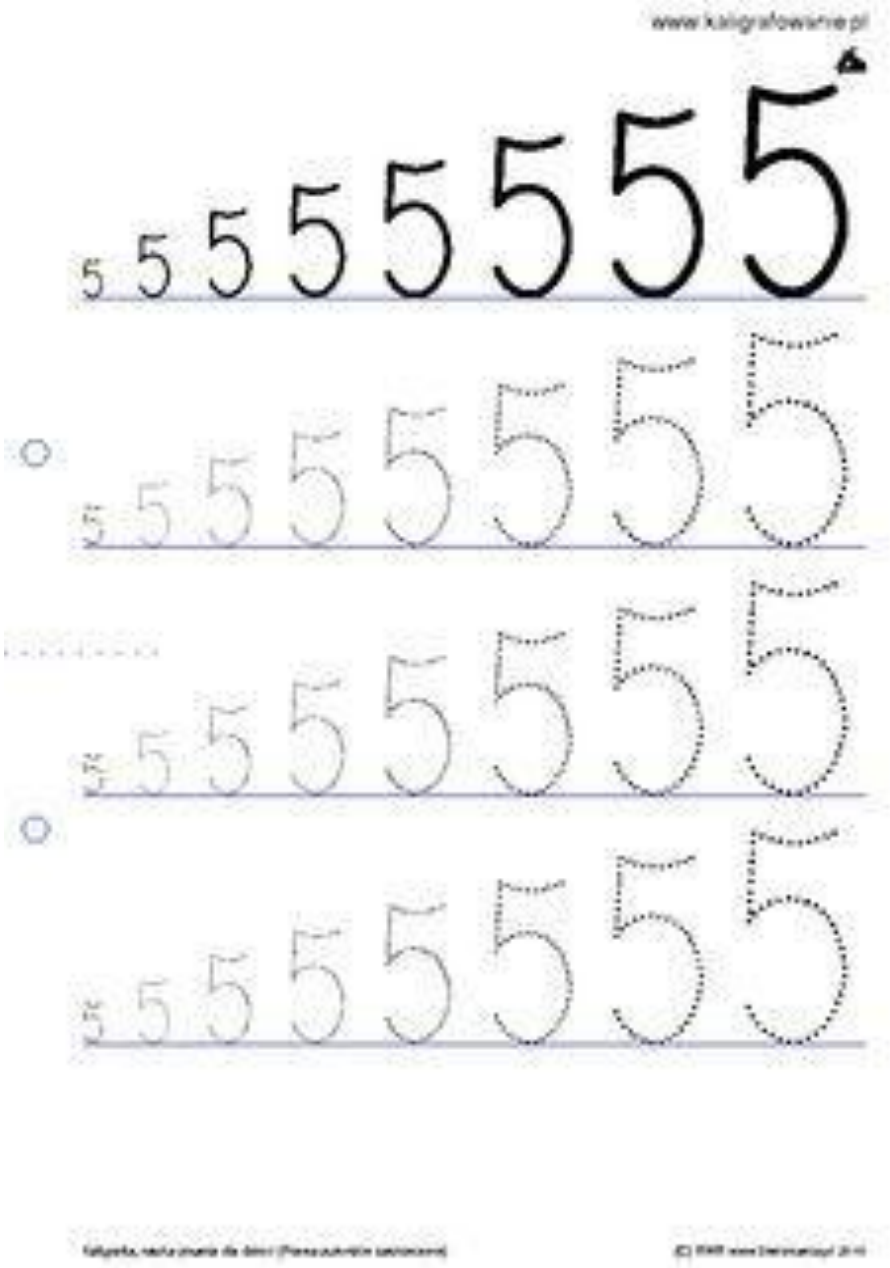
www.kaligrafowanie.pl