Arkusz nr 6

Zapisz w kwadratowym polu liczbę, która stanowi wynik dodawania.

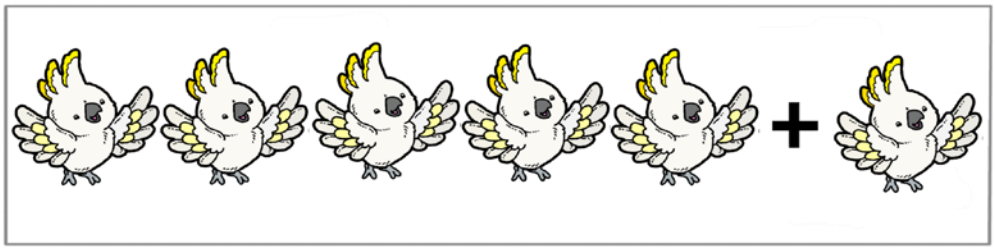

+ = ☐

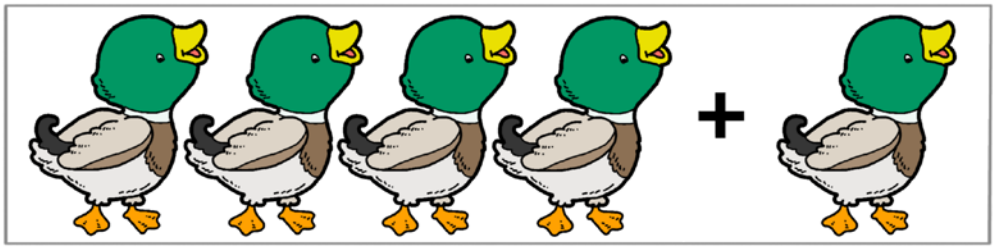

+ = ☐

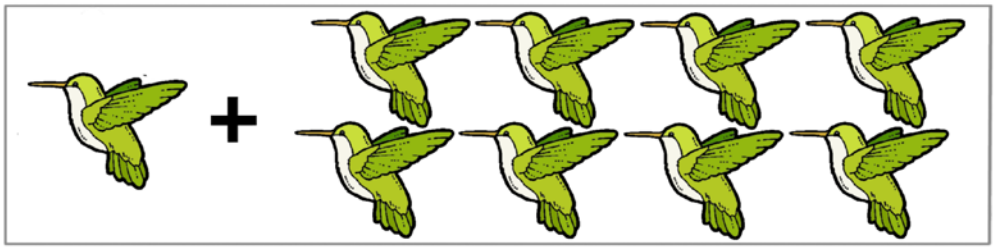

+ = ☐

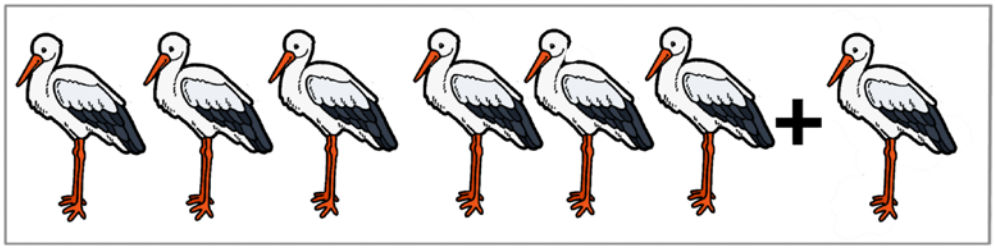

+ = ☐

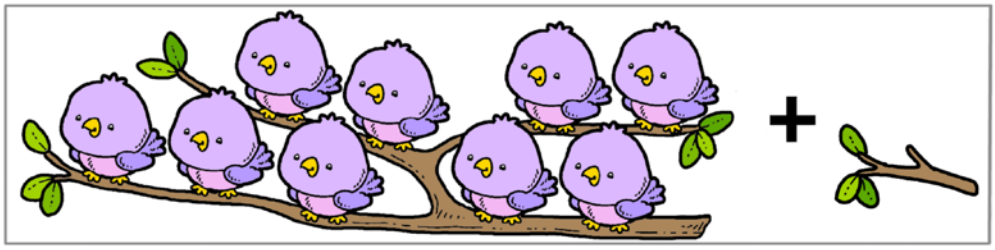

+ = ☐

Copyright©SuperKid.pl